Tally Chart

To make and interpret a tally chart.

Collect information to find out which party foods are the most and least popular in your class.

Party Food	Tally	Total
Sausage rolls 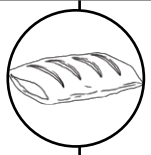		
Crisps 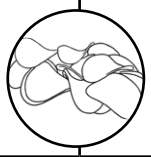		
Carrot and cucumber sticks 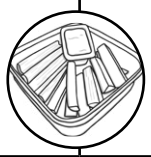		
Sandwiches 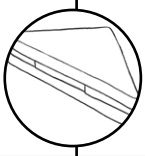		
Jelly 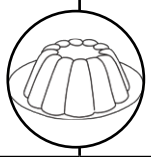		
Popcorn 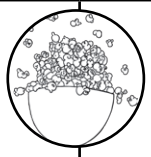		
Cake 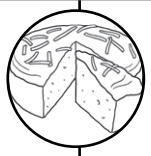		
Cheese and pineapple 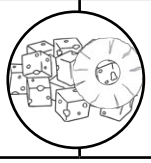		

Which party food is the most popular? _____

Which party food is the least popular? _____